Tell the Time: Writing the Time

Write the time shown on each clock.

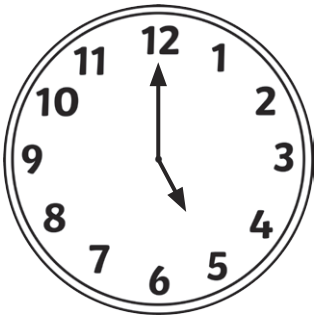

_____

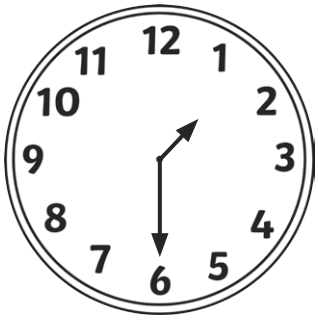

_____

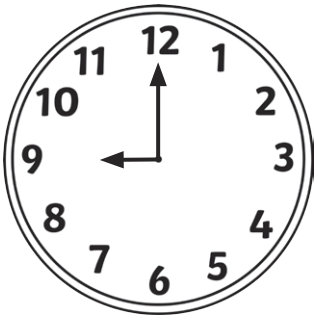

_____

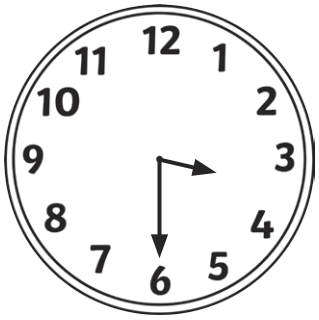

_____

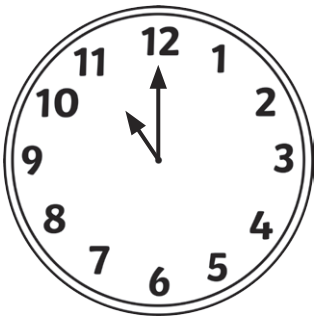

_____

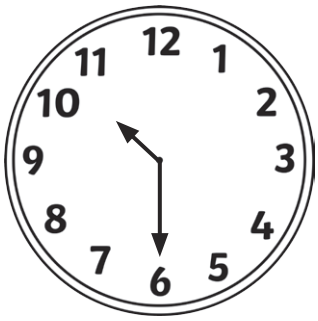

_____

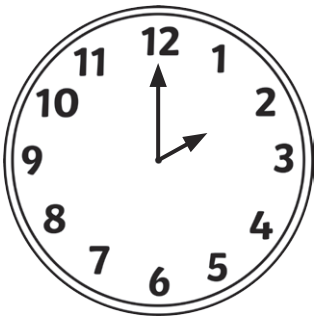

_____

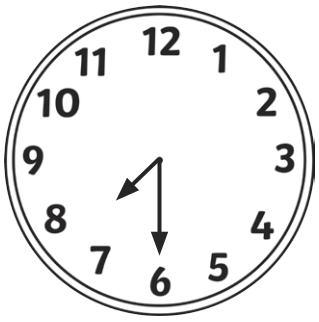

_____

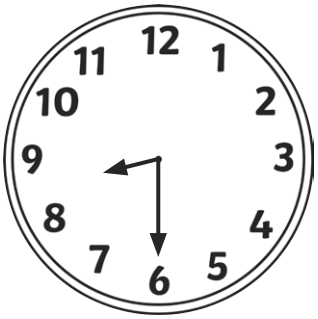

_____

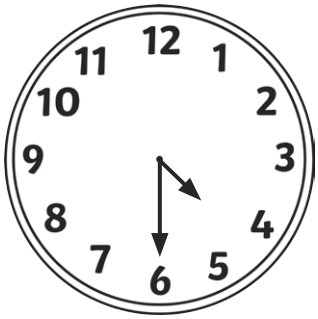

_____

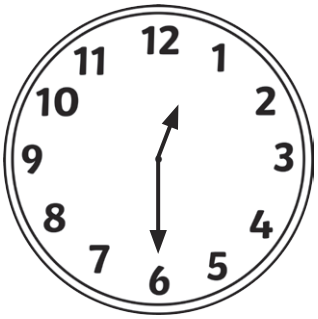

_____

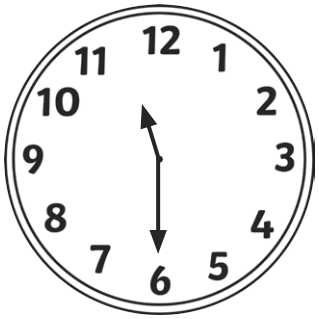

_____

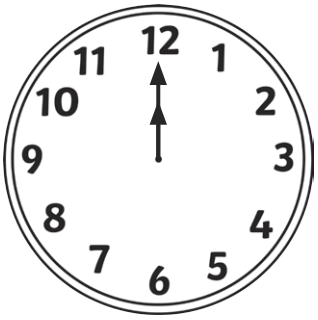

_____

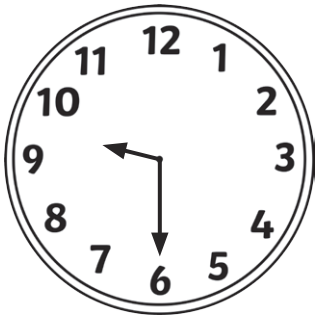

_____

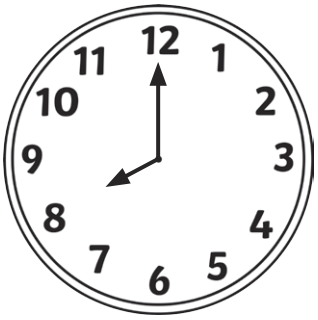

_____

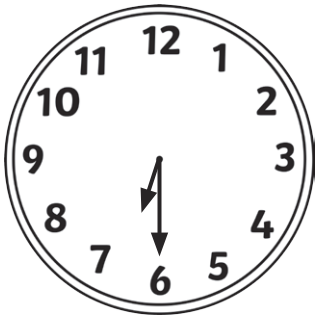

_____

visit twinkl.com

Tell the Time: Drawing the Time

Draw the time on each clock.

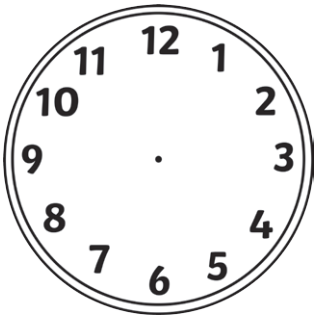

10:30

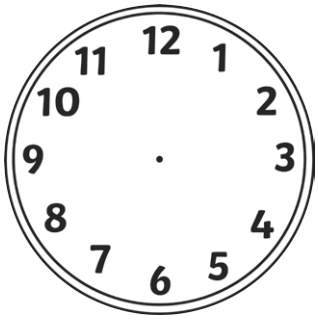

12:00

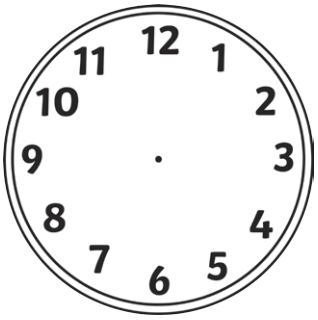

9:30

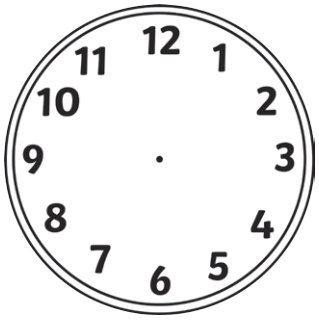

1:30

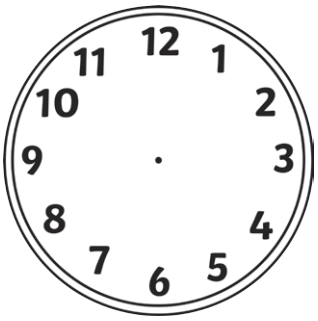

2:30

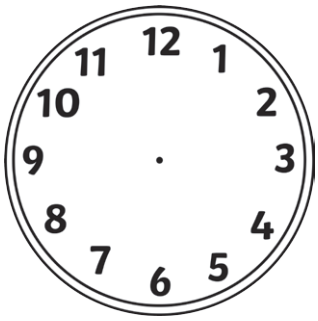

7:00

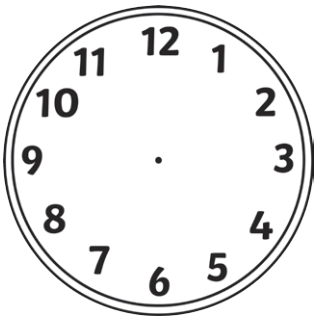

8:30

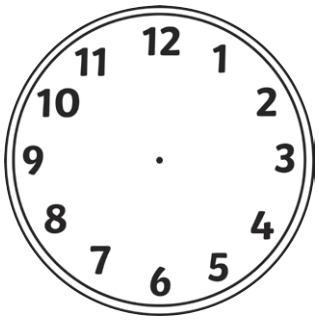

11:00

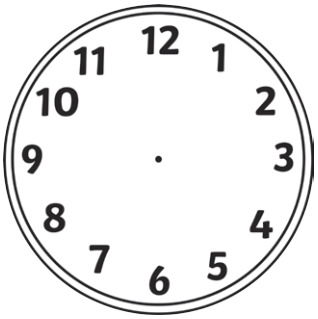

5:30

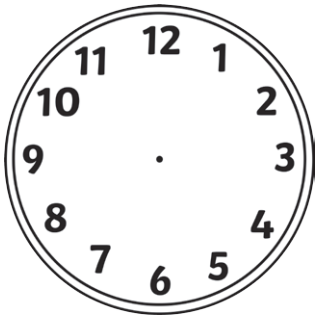

7:30

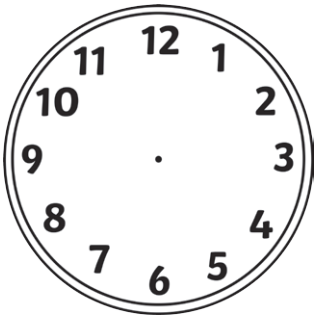

6:30

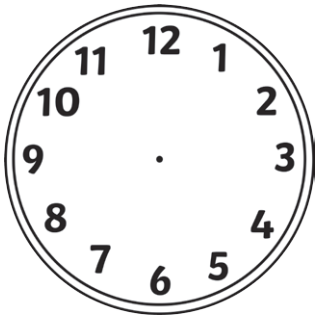

3:00

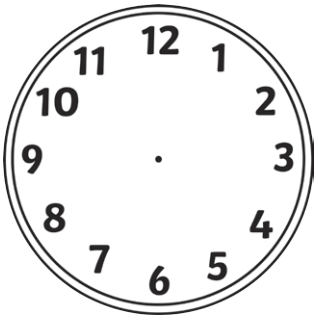

4:30

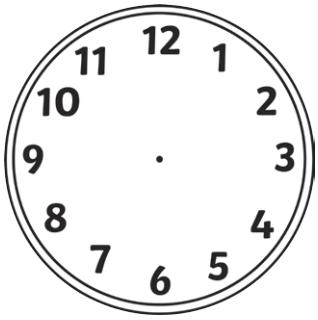

12:30

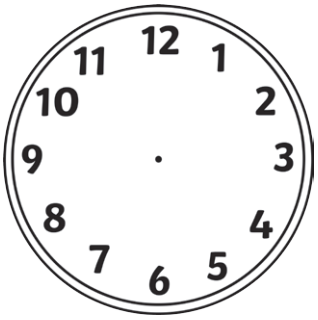

3:30

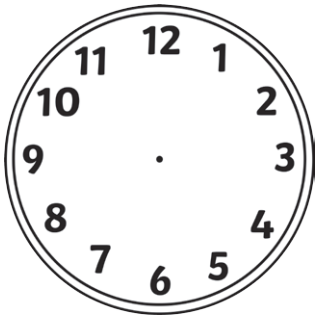

4:00

visit twinkl.com

Tell the Time: Writing the Time
Answers

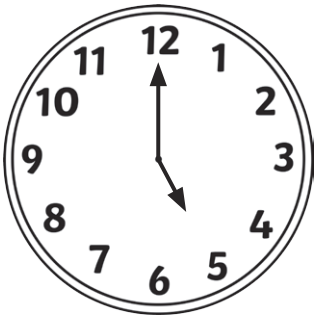

5 o'clock

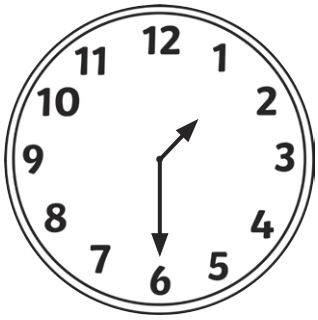

half past 1

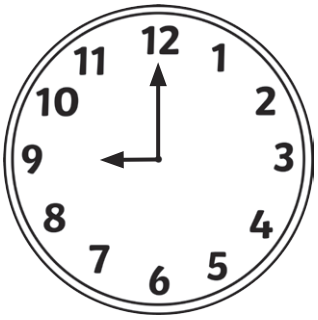

9 o'clock

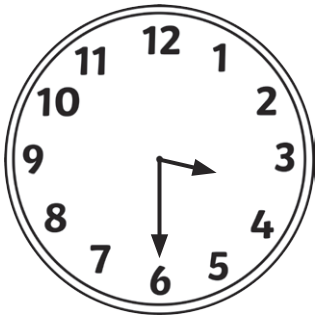

half past 3

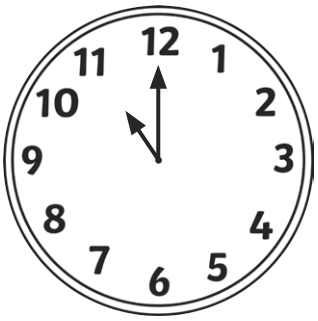

11 o'clock

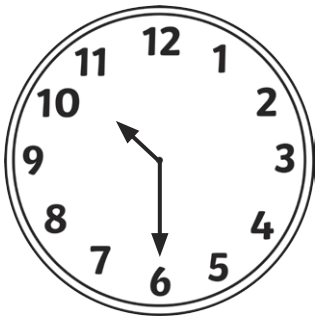

half past 10

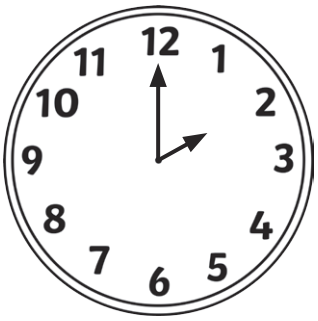

2 o'clock

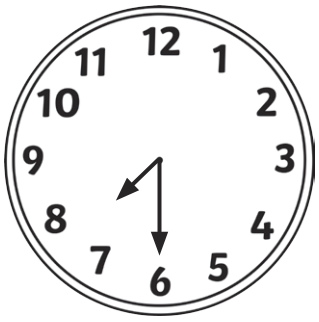

half past 7

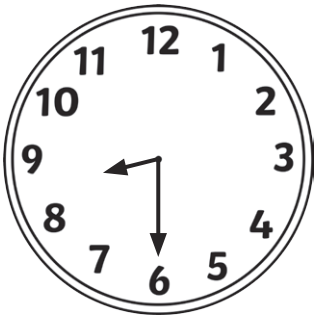

half past 8

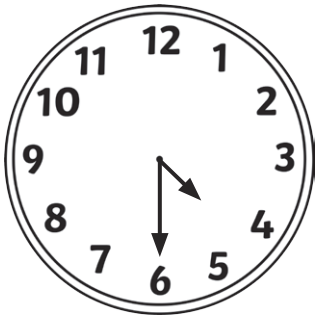

half past 4

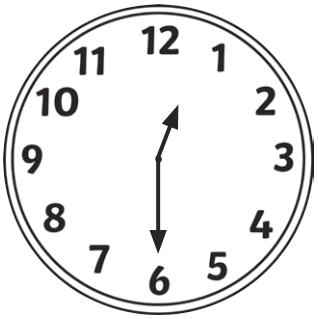

half past 12

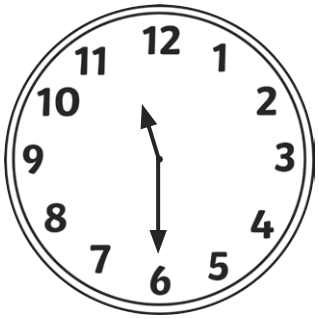

half past 11

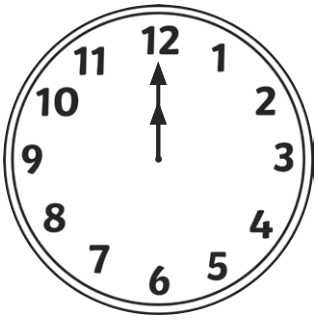

12 o'clock

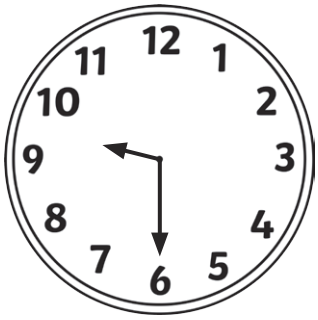

half past 9

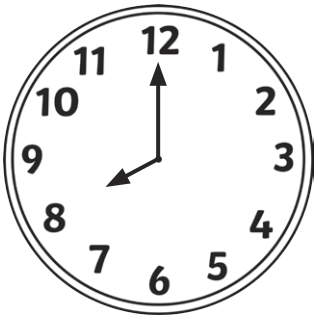

8 o'clock

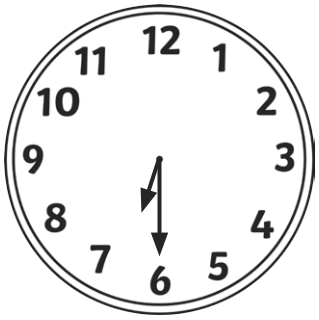

half past 6

Tell the Time: Drawing the Time
Answers

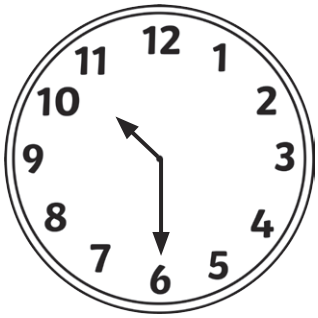
10:30

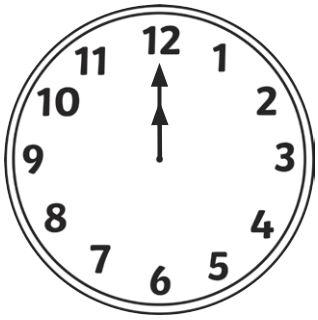
12:00

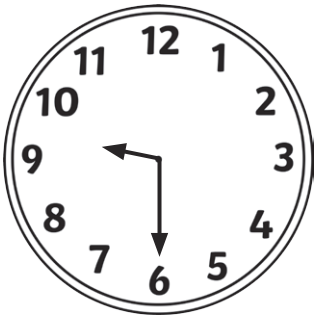
9:30

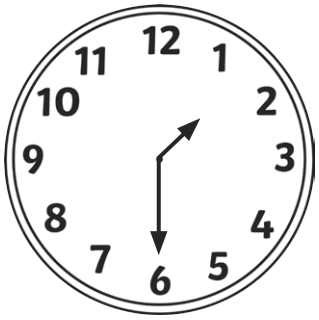
1:30

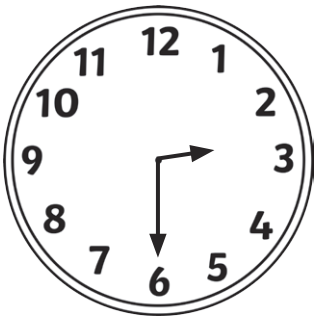
2:30

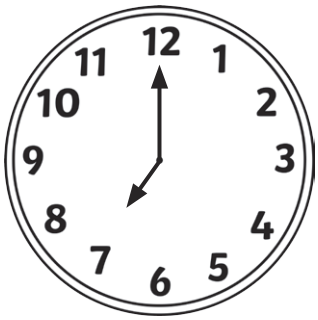
7:00

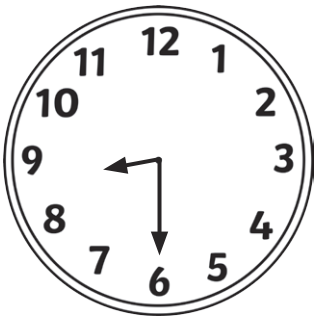
8:30

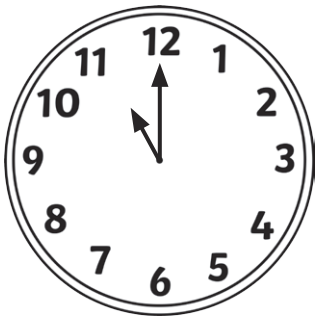
11:00

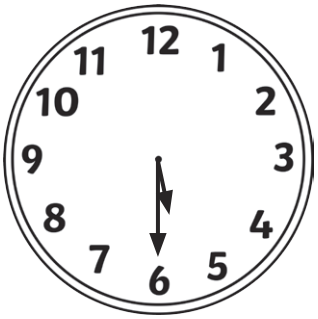
5:30

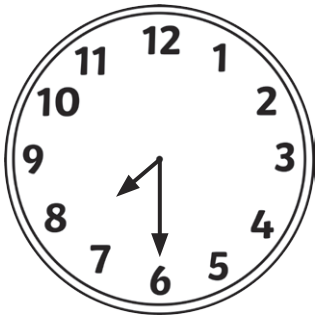
7:30

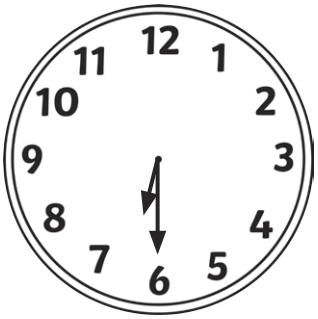
6:30

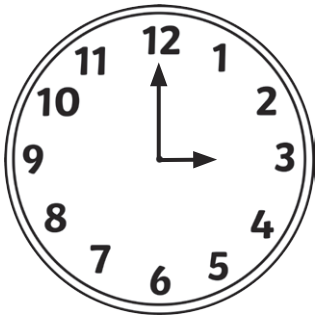
3:00

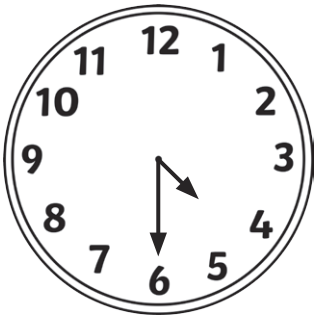
4:30

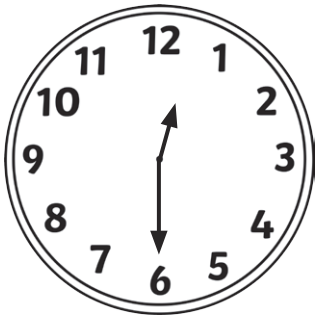
12:30

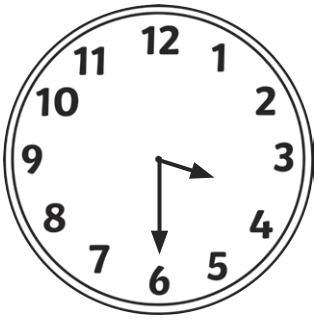
3:30

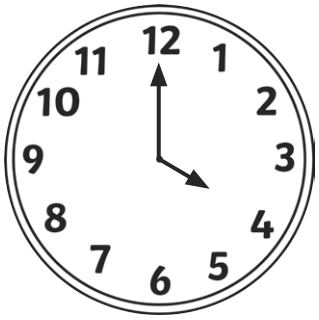
4:00