Tell the Time: Writing the Time

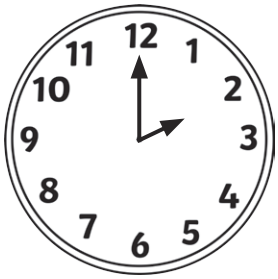

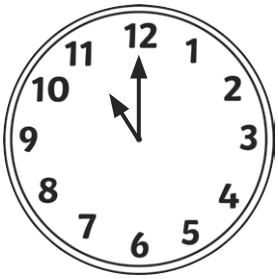

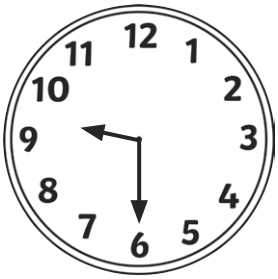

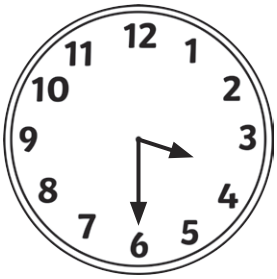

Write the time that is **1 hour after** the time on each clock.

_____ _____ _____ _____

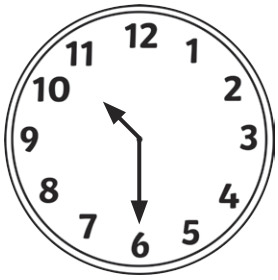

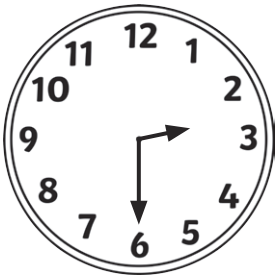

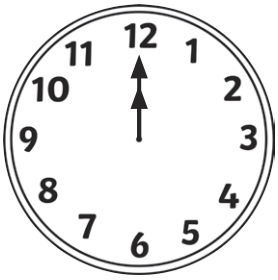

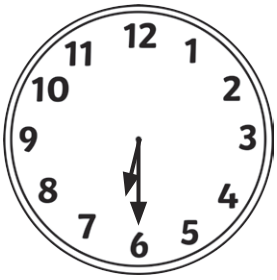

Write the time that is **1 hour before** the time on each clock.

_____ _____ _____ _____

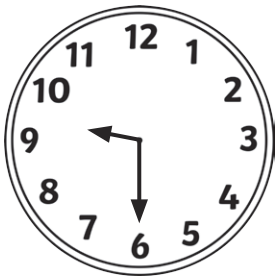

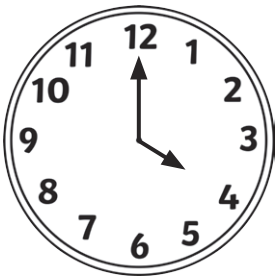

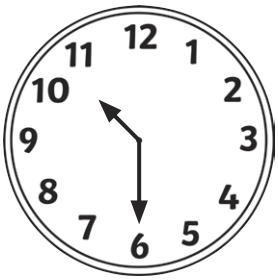

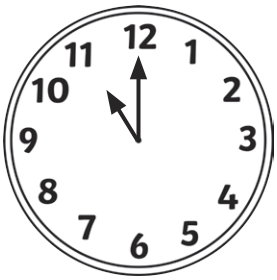

Write the time that is **half an hour after** the time on each clock.

_____ _____ _____ _____

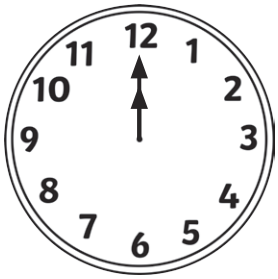

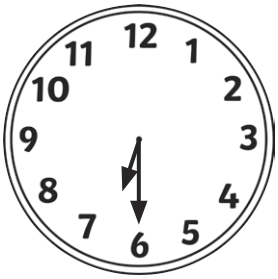

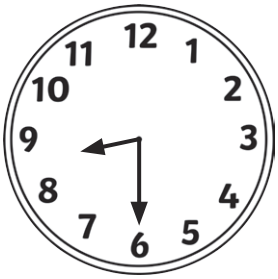

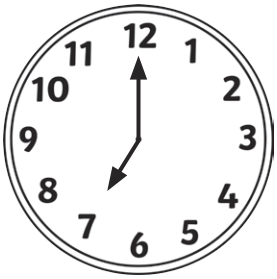

Write the time that is **half an hour before** the time on each clock.

_____ _____ _____ _____

visit twinkl.com

Tell the Time: Drawing the Time

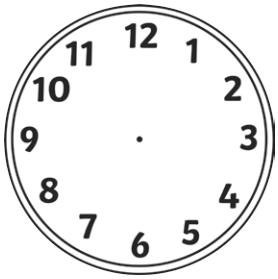

Draw the time on each clock that is **1 hour after** the given time.

10:30

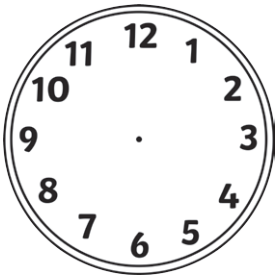

12:30

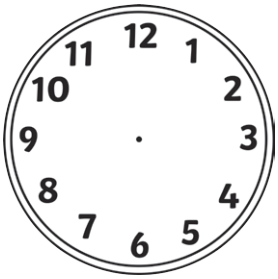

9:00

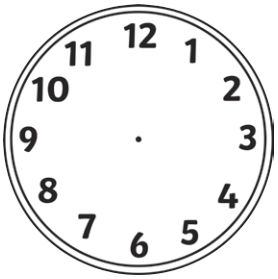

11:00

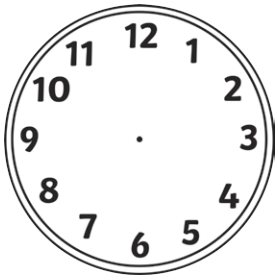

Draw the time on each clock that is **1 hour before** the given time.

2:30

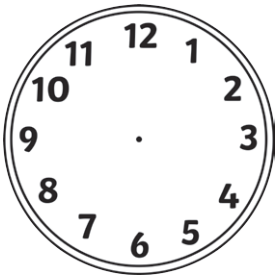

4:30

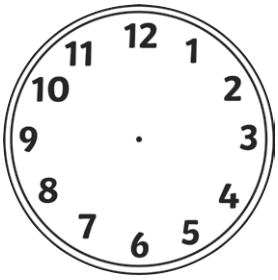

8:00

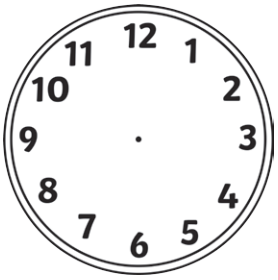

1:30

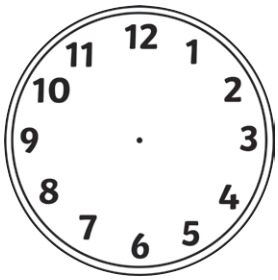

Draw the time on each clock that is **half an hour after** the given time.

5:30

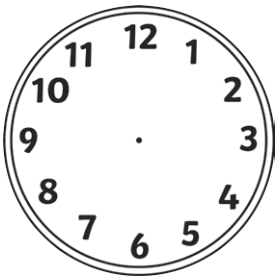

6:00

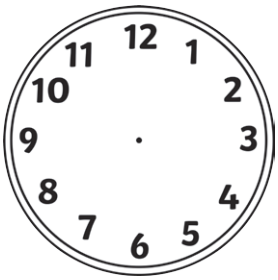

11:00

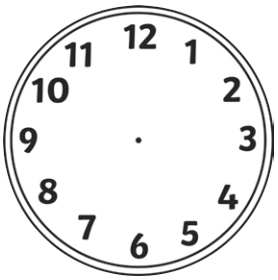

12:00

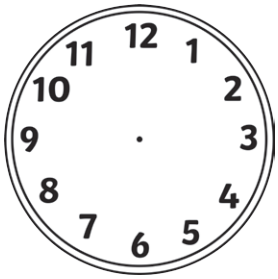

Draw the time on each clock that is **half an hour before** the given time.

4:30

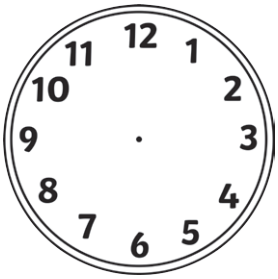

12:00

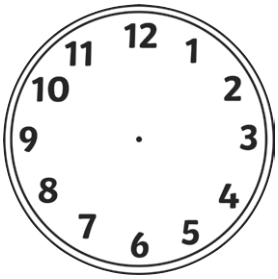

3:00

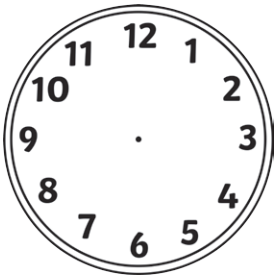

4:00

visit twinkl.com

Writing the Time **Answers**

Write the time that is **1 hour after** the time on each clock.

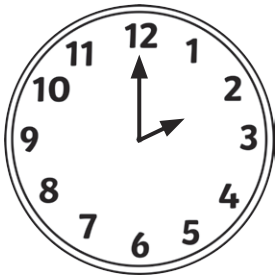

3 o'clock

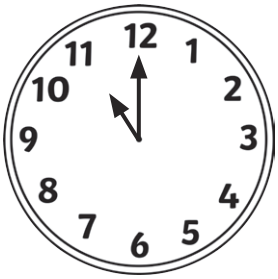

12 o'clock

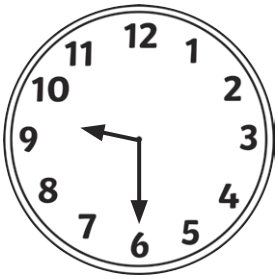

half past 10

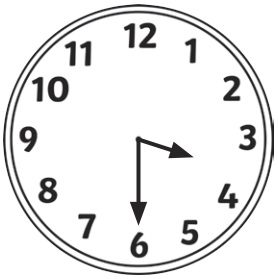

half past 4

Write the time that is **1 hour before** the time on each clock.

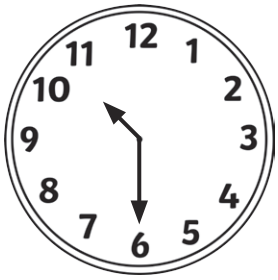

half past 9

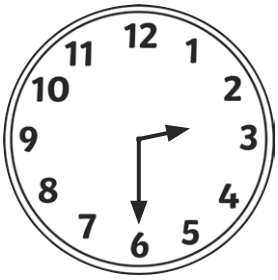

half past 1

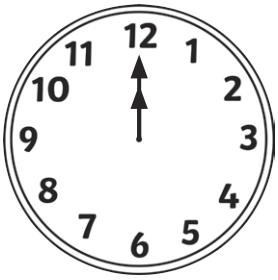

11 o'clock

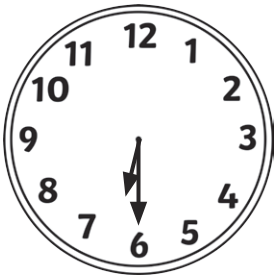

half past 5

Write the time that is **half an hour after** the time on each clock.

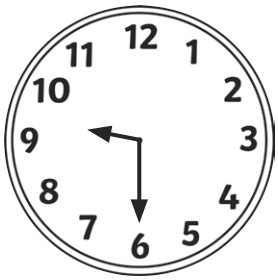

10 o'clock

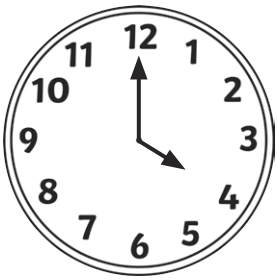

half past 4

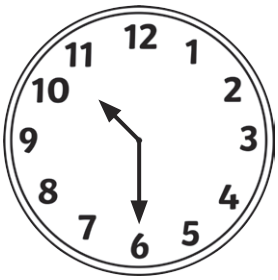

11 o'clock

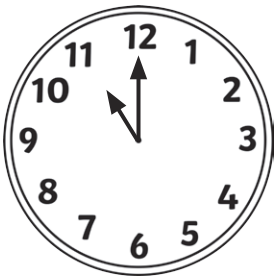

half past 11

Write the time that is **half an hour before** the time on each clock.

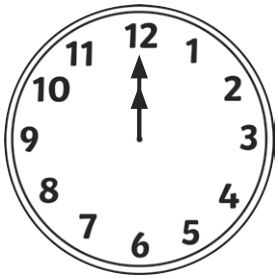

half past 11

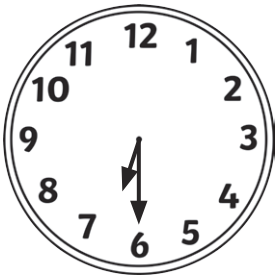

6 o'clock

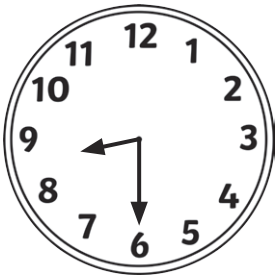

8 o'clock

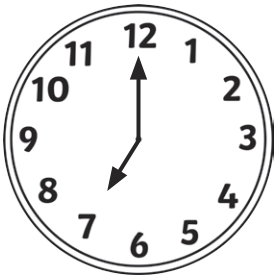

half past 6

Drawing the Time **Answers**

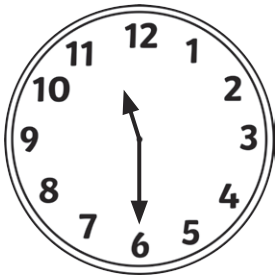

Draw the time on each clock that is **1 hour after** the given time.

10:30

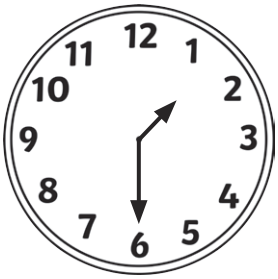

12:30

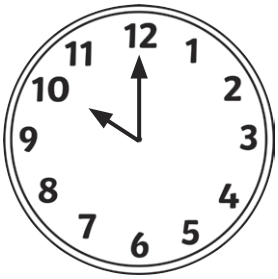

9:00

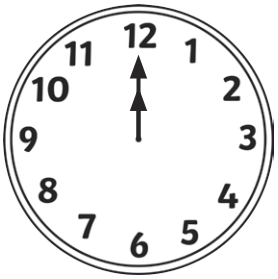

11:00

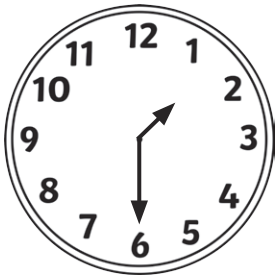

Draw the time on each clock that is **1 hour before** the given time.

2:30

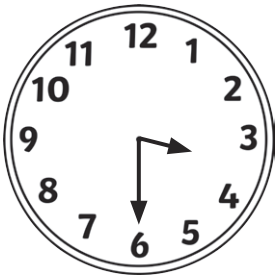

4:30

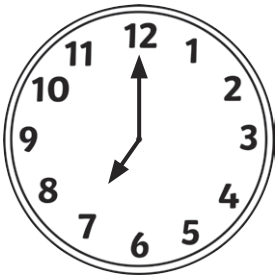

8:00

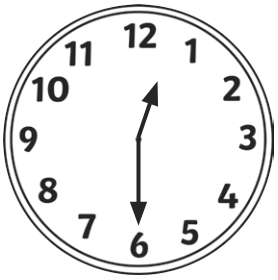

1:30

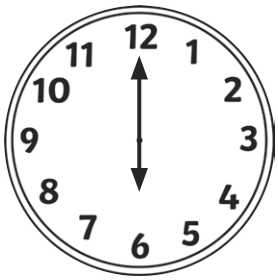

Draw the time on each clock that is **half an hour after** the given time.

5:30

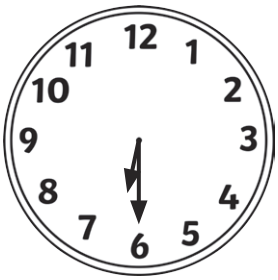

6:00

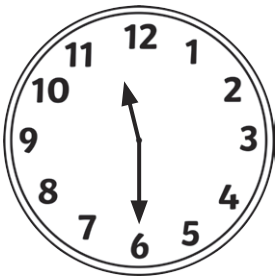

11:00

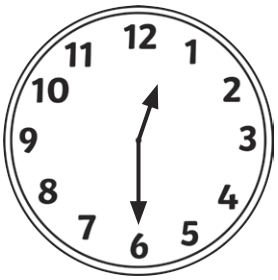

12:00

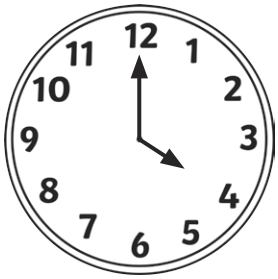

Draw the time on each clock that is **half an hour before** the given time.

4:30

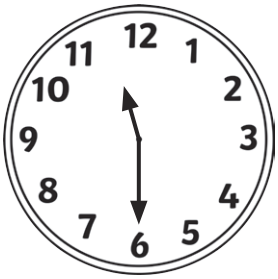

12:00

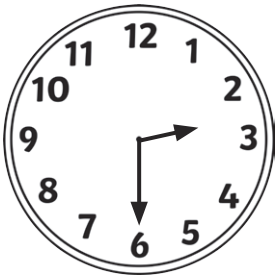

3:00

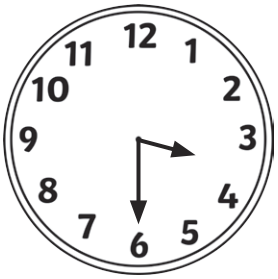

4:00